1.

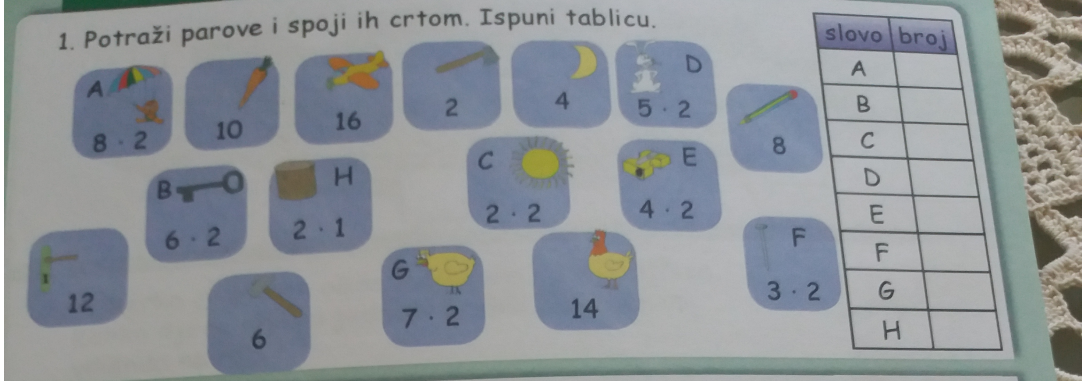

Potraži parove i spoji ih crtom. Ispuni tablicu.

slovo	broj
A	
B	
C	
D	
E	
F	
G	
H	

2.

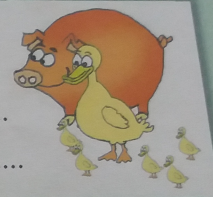

Koliko nogu imaju 3 patke i 2 praščića?

Račun: .....

Odgovor: .....

3.

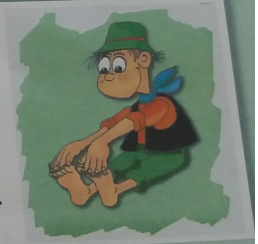

Koliko prstiju imamo na obje ruke i noge?

Račun: .....

Odgovor: .....

4.

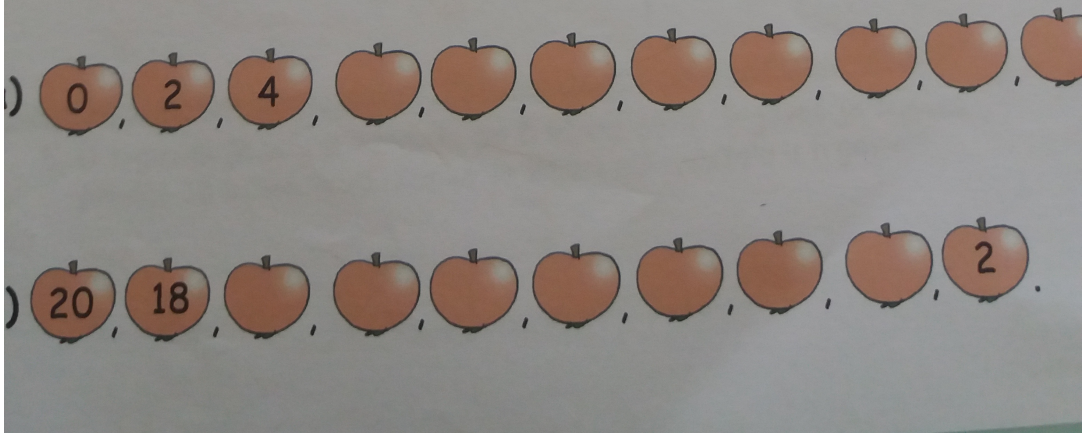

Upiši odgovarajuće brojeve.